LEARNING IMPACT
Digital Series

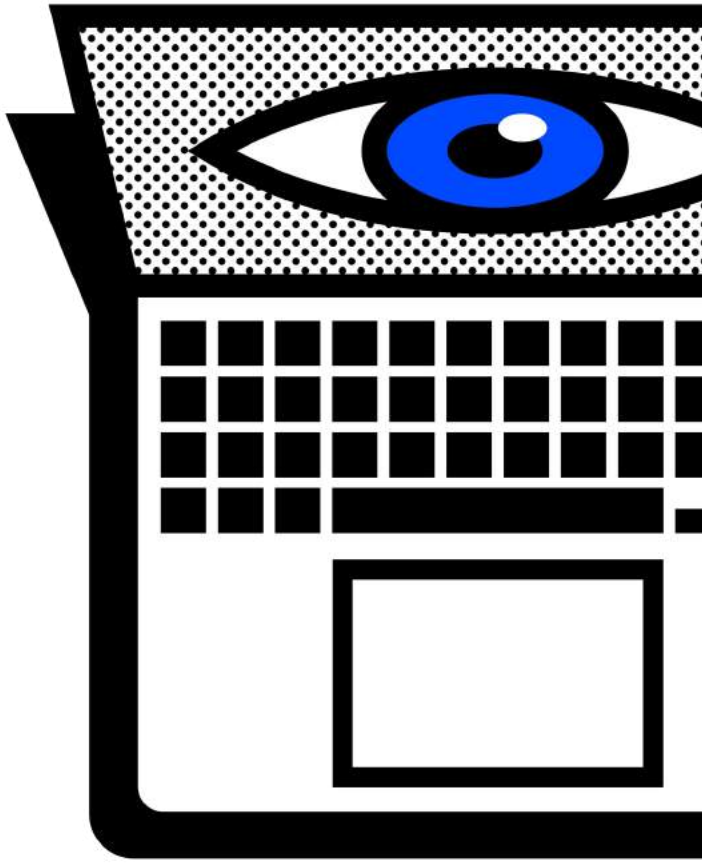

# AVOID ASSESSMENT PITFALLS

#LearningImpactSeries

Powered by LearnUpon

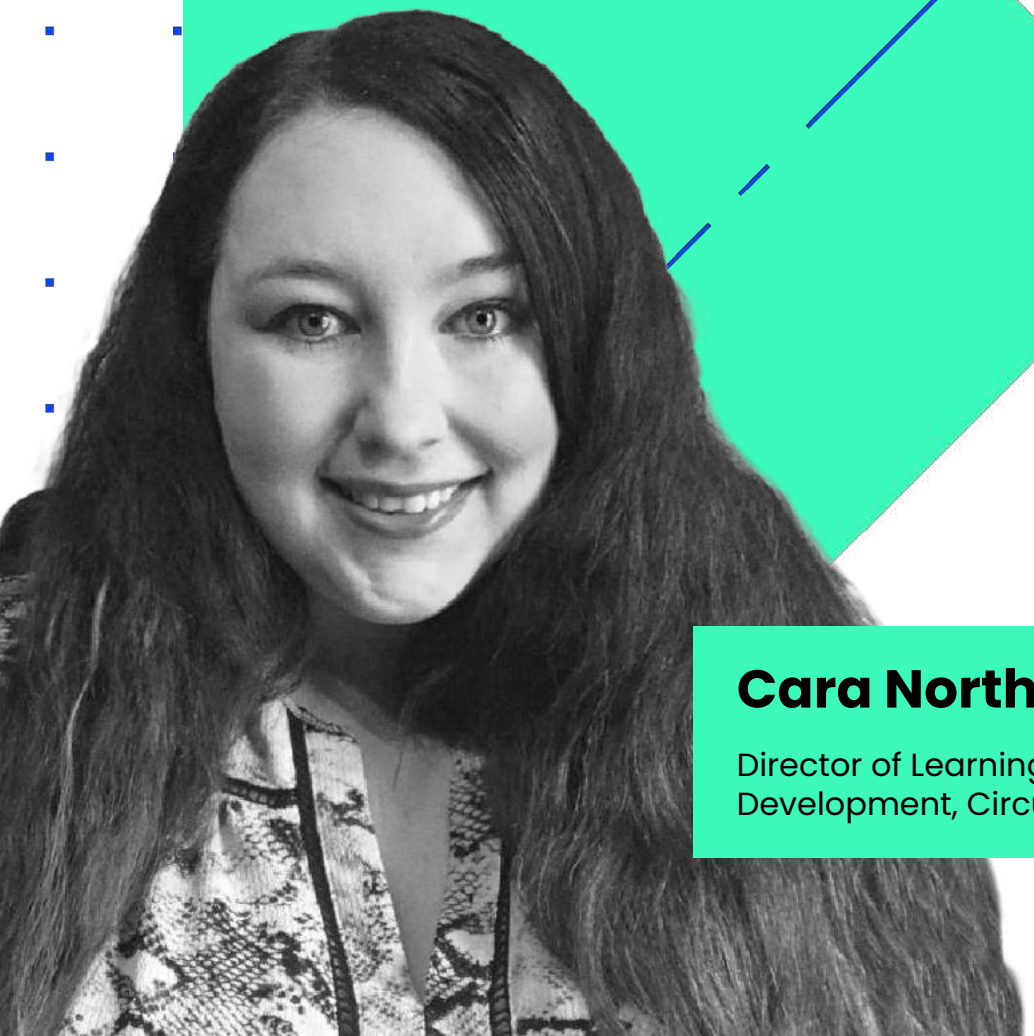

## Cara North

Director of Learning & Development, Circulo Health

- An award-winning learning experience leader who has worked for some of the biggest organizations in corporate and higher education settings
- Started her career as an “accidental instructional designer” at Amazon before transitioning into higher education, working at The Ohio State University
- Currently the Director of Learning and Development, Circulo Health
- A self-proclaimed social media junkie, you can find her sharing content on her YouTube channel, Unfiltered ID, or on the podcast Instructional ReDesign that she co-founded with Joseph Suarez.

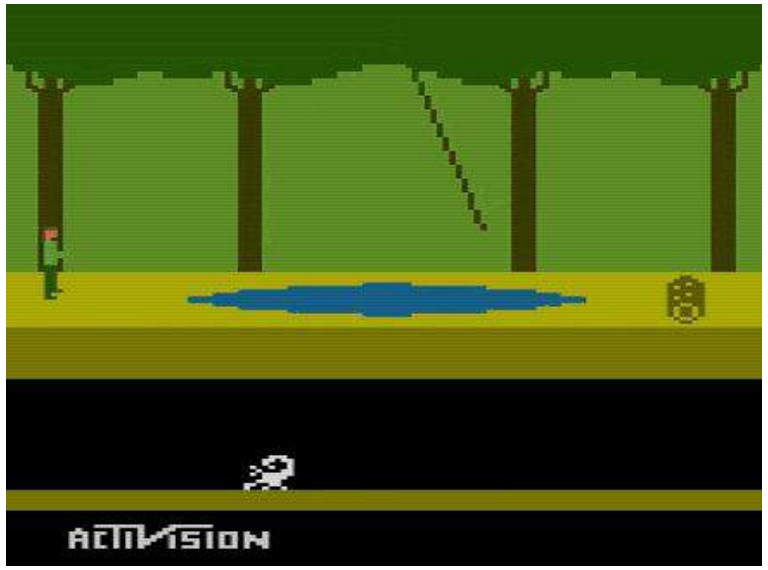


# PITFALLS

Common item-writing errors that make questions **EASIER**

Powered by LearnUpon

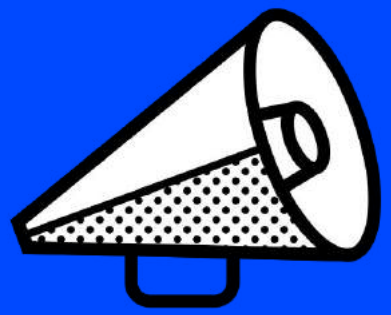

# PITFALL #1:
# THE JEOPARDY CLUE

Powered by LearnUpon

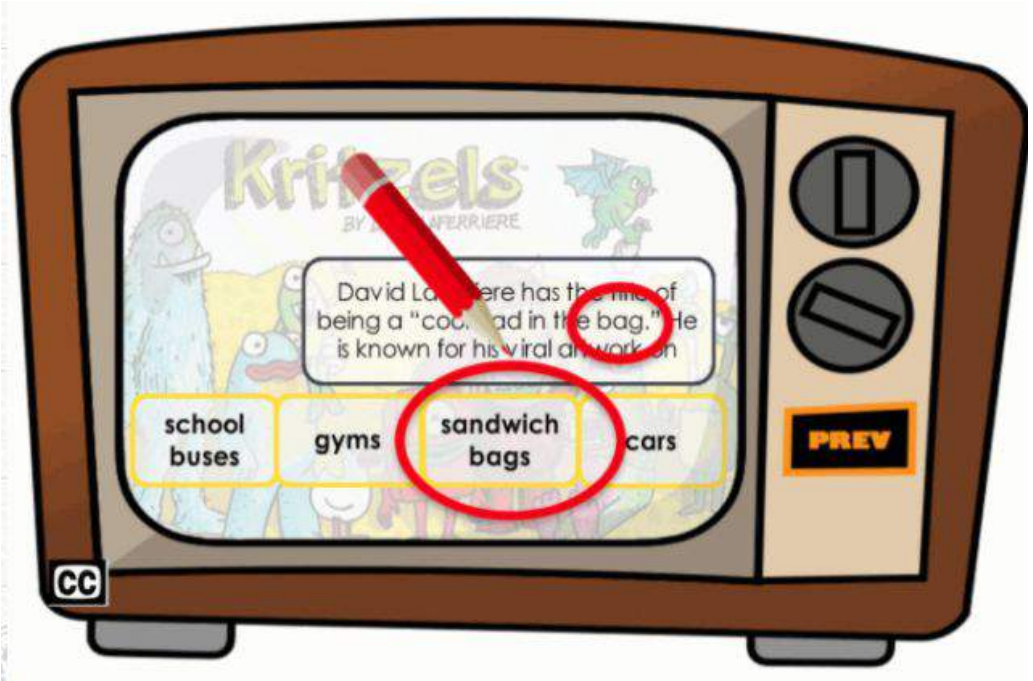


# A clue in the stem points test-takers to the correct answer choice

# You often see this on jeopardy

Powered by LearnUpon

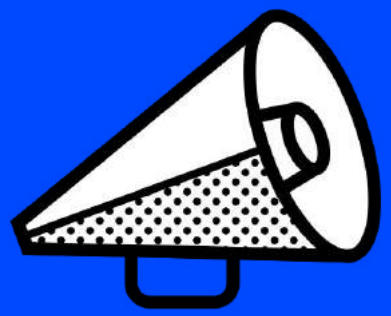

# PITFALL #2: THE GRAMMATICAL CLUE

Powered by LearnUpon

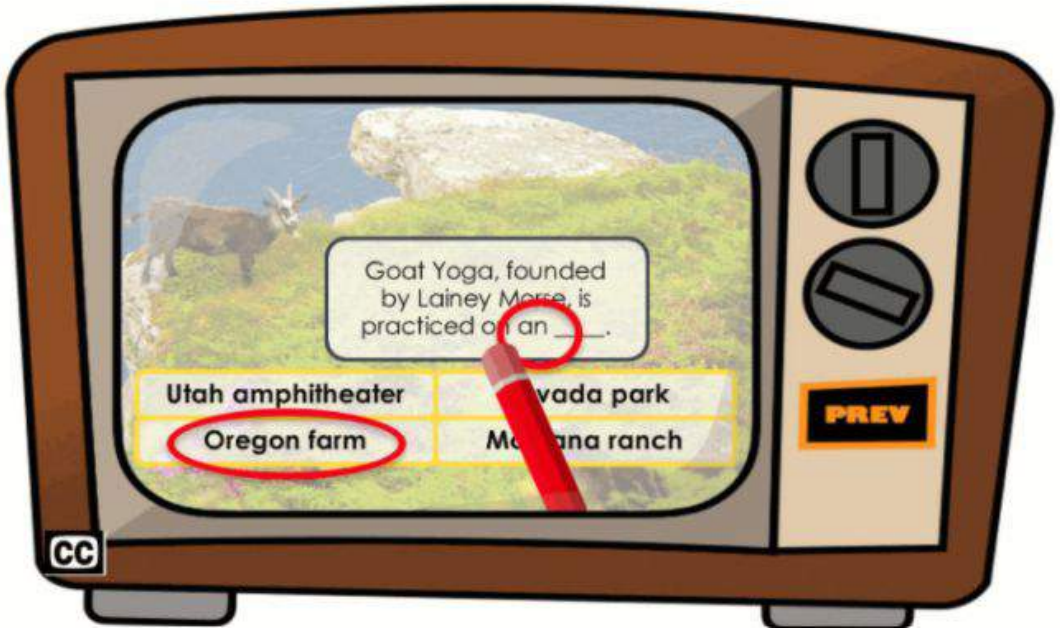


# A grammatical cue points test-takers to the correct answer choice

Powered by LearnUpon

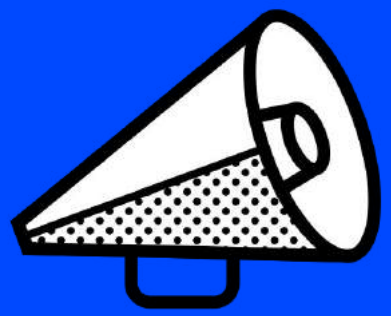

# PITFALL #3:
# BAD SYNTAX

Powered by LearnUpon

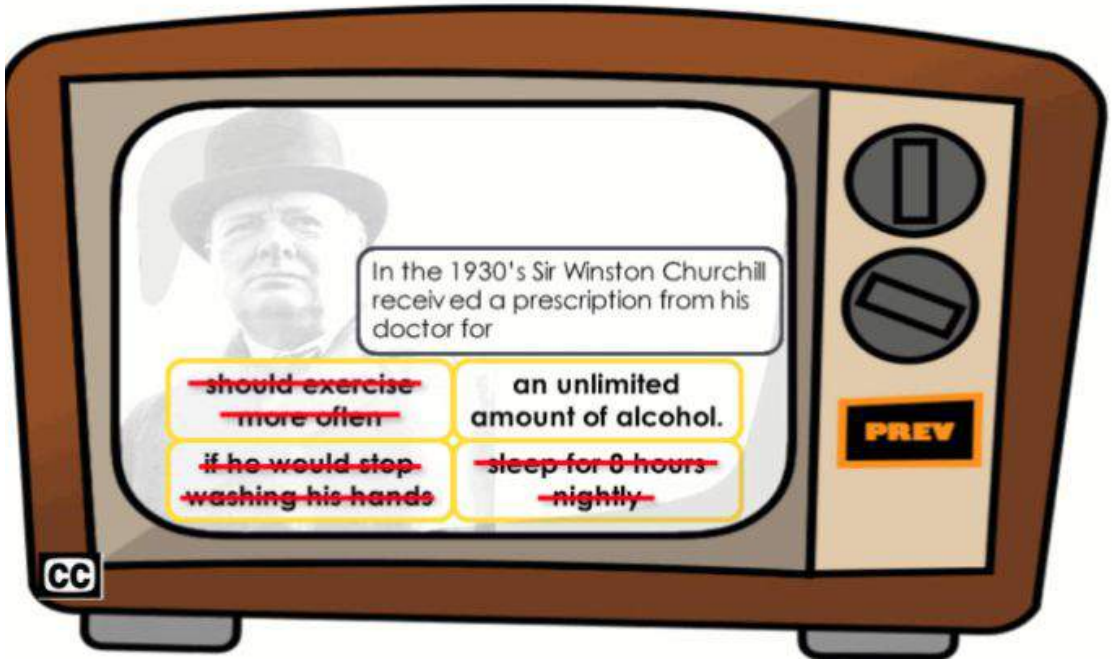


# Sentence structure that makes only one answer choice correctly fit the question stem

Powered by LearnUpon

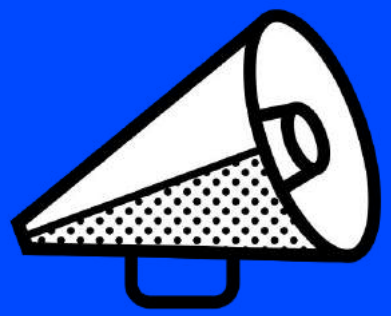

# PITFALL #4: ABSOLUTES

Powered by LearnUpon

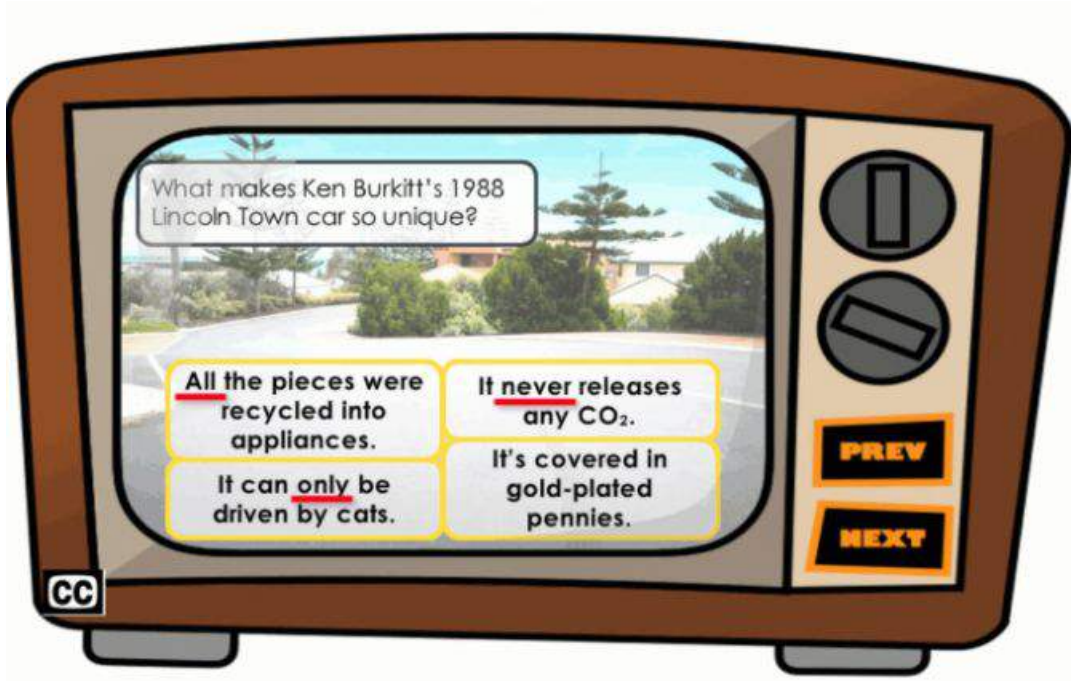


# Answer choices with words like “all”, “every”, “always”, “only”, “never”, and “none”

Powered by LearnUpon

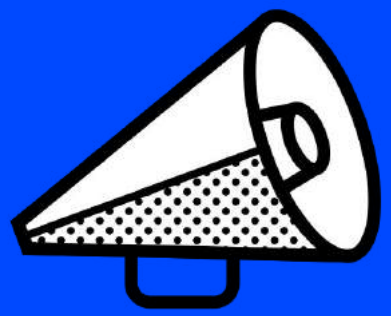

# PITFALL #5: LONGEST CHOICE IS CORRECT

Powered by LearnUpon

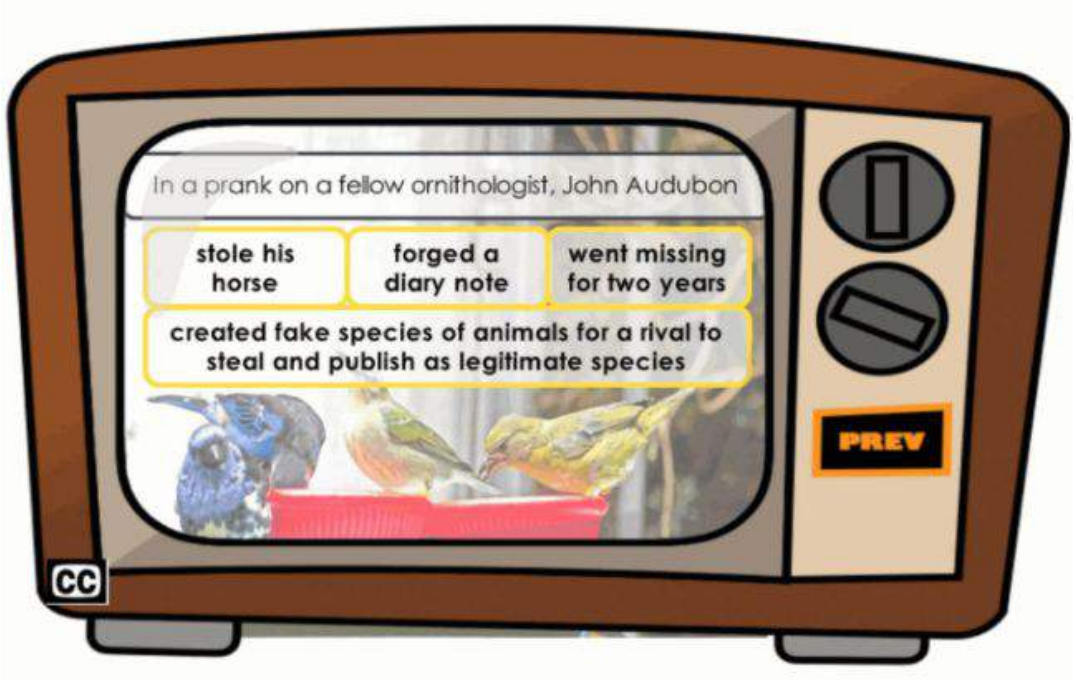


# The longest answer stands out and test-takers are drawn to the longest answer choice

Powered by LearnUpon

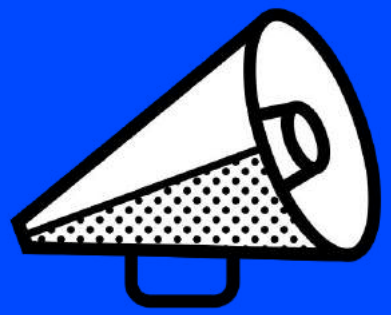

# PITFALL #6: CONVERGENCE

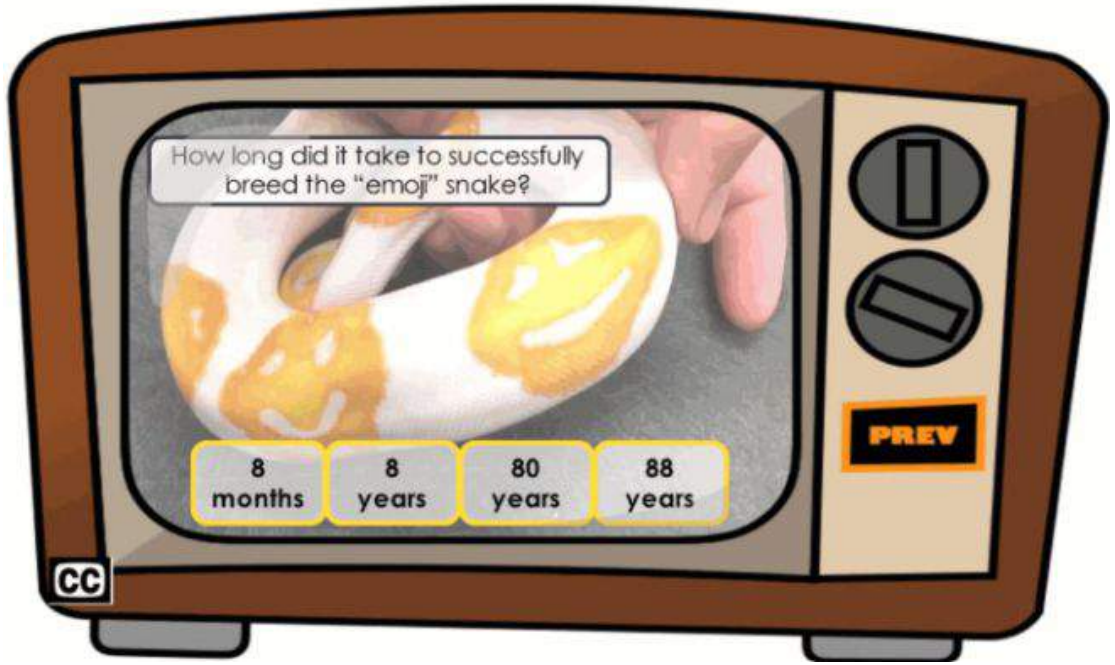

Powered by LearnUpon

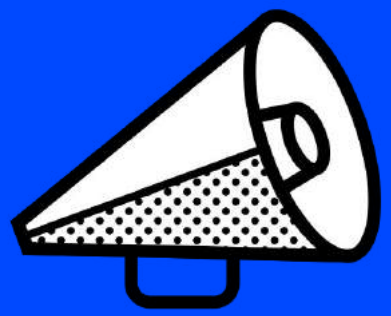

**Convergence occurs when there are multiple answer choices with the same answer (or part of the same answer)**

Powered by LearnUpon

# PITFALL #7: IMPLAUSIBLE CHOICES

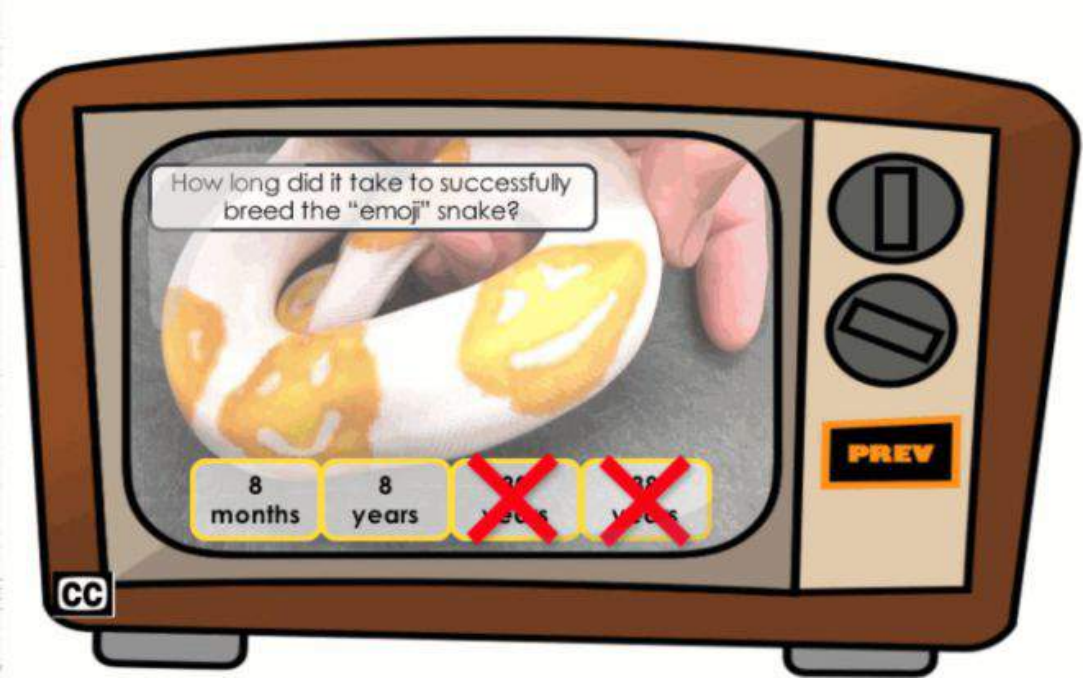

Powered by LearnUpon

# Answer choices are not plausible and can be easily eliminated

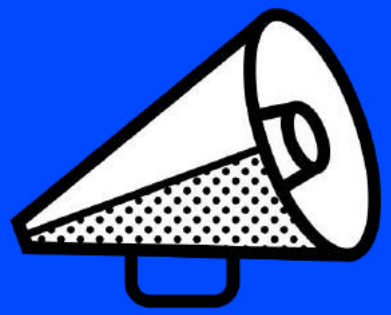

Powered by LearnUpon

# PITFALL #8:

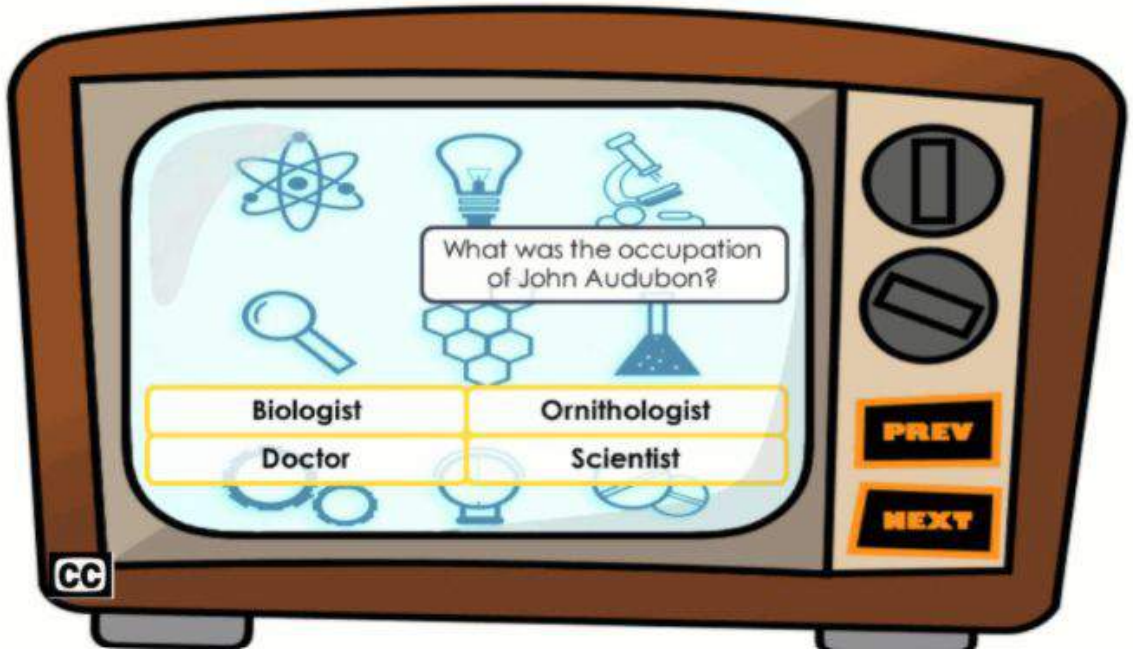

# THE GWEN STEFANI

Powered by LearnUpon

# One question is a hollaback (provides the correct answer to another question)

Powered by LearnUpon

# PLAY THE GAME

2019 Best of Show Non-Vendor DemoFest winner at The eLearning Guild's Learning Solutions Conference

2019 Association for Education Communications and Technology (AECT) Learning Artifact of the Year award, Learner Engagement division.

Play the game at https://go.osu.edu/sme3

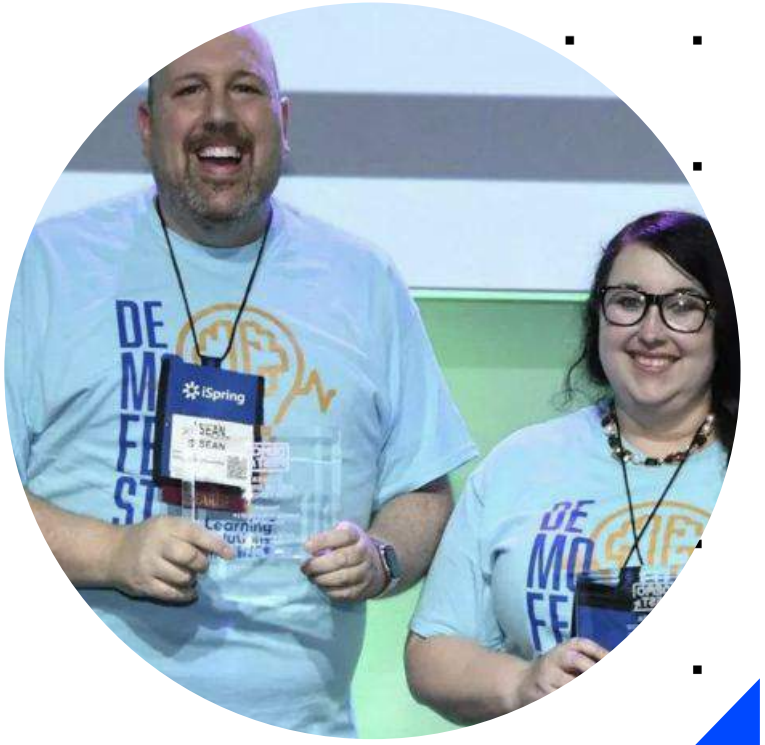


Powered by LearnUpon

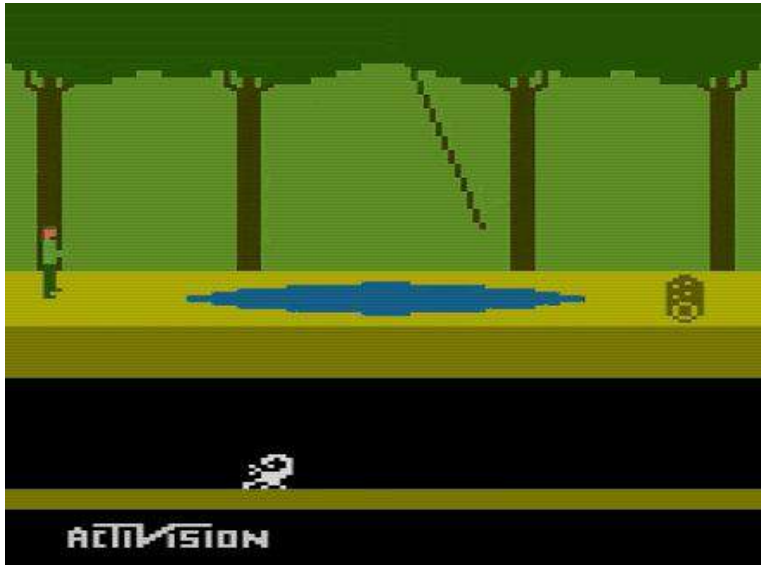


# MORE PITFALLS

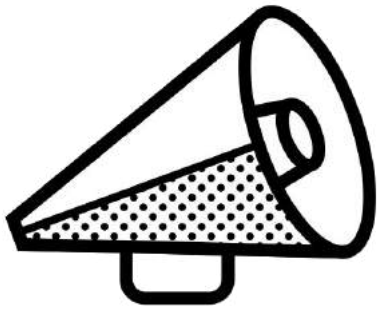

Common item-writing errors that make questions **MORE DIFFICULT**

Powered by LearnUpon

# WHICH OF THE FOLLOWING IS A TRUE STATEMENT?

Powered by LearnUpon

# MEANINGLESS STEM

Which of the following is a true statement?

A. Orcas and bottlenose dolphins are members of the same family.

B. Orcas are in the scientific suborder that includes all baleen whales.

C. Orcas swim in organized family hunting groups called packs.

D. Orcas stand out because of their black and white skin.

Powered by LearnUpon

# MEANINGLESS STEM REVISED

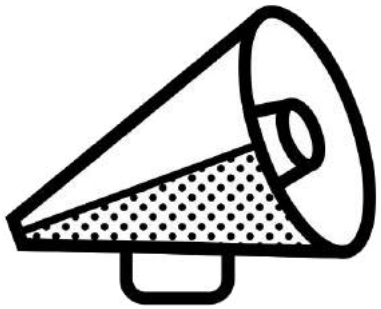

To which scientific order do orcas belong?

A. Odontoceti (toothed whales)
B. Eschrichtiidae (gray whales)
C. Mysticeti (baleen whales)
D. Balaenidae (right whales)

Powered by LearnUpon

# TMI: TOO MUCH INFORMATION TEACHING IN THE STEM

Powered by LearnUpon

# TEACHING STEM

The first arcade video game, Computer Space, was created in 1971. It used 7400-series TTL integrated circuits. What is an integrated circuit?

A. A semiconductor wager on which multiple resistors, capacitor, and transistors are fabricated
B. A semiconductor device with three connections.
C. A device to store an electric charge.
D. A device with a defined resistance to an electric current.

Powered by LearnUpon

# TEACHING STEM REVISED

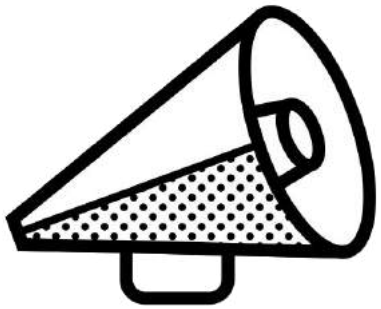

What is an integrated circuit?

A. A semiconductor wager on which multiple resistors, capacitor, and transistors are fabricated

B. A semiconductor device with three connections.

C. A device to store an electric charge.

D. A device with a defined resistance to an electric current.

Powered by LearnUpon

# MY BLOOD TYPE IS B-: THE NEGATIVE STEM

Powered by LearnUpon

# NEGATIVE STEM

All of the following fire extinguishers can be used on a Class A fire **except**:

A. Water foam

B. Carbon dioxide

C. Wet chemical

D. Dry powder

Powered by LearnUpon

# NEGATIVE STEM REVISED

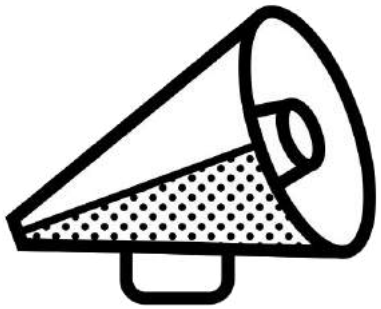

What type of fire extinguisher should be used on a Class B fire?

A. Water foam
B. Carbon dioxide
C. Wet chemical
D. Dry powder

Powered by LearnUpon

# INCOMPLETE STEM: COMPUTERS ARE

Powered by LearnUpon

# INCOMPLETE STEM

Computers are:

A. Electronic devices for storing and processing data
B. Something used for mathematical calculations
C. Mobile devices for communication
D. Resources that provide information on many subjects

Powered by LearnUpon

# INCOMPLETE STEM REVISED

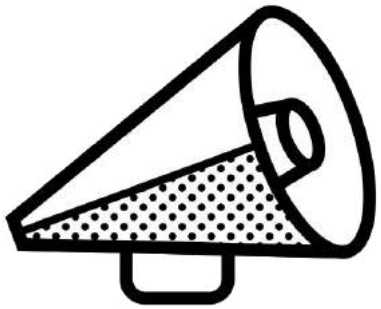

An electronic device for storing and processing data is called a:

A. Computer
B. Television
C. Calculator
D. CD-ROM

Powered by LearnUpon

# BLA BLA BLA: WORDY ANSWER CHOICES

Powered by LearnUpon

# WORDY ANSWER CHOICES

Which is a prototype?

A. A first, typical or preliminary model of something, usually a machine or other invention, from which other forms are developed or copied, usually after significant design testing and/or experimentation.

B. The first model, device, or finished product having come off an assembly line or finished a manufacturing process, ready for packaging, shipment, or direct implementation.

C. An experimental phase during which a hypothesis is testing through the completion of step-wise investigations, each involving the change of a single variable.

Powered by LearnUpon

# WORDY CHOICES REVISED

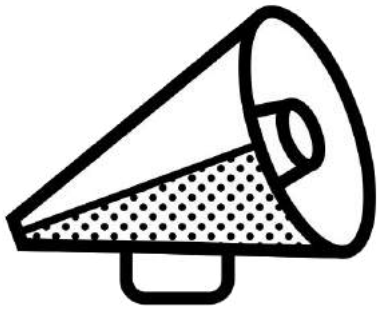

What is the name for the stage of the design process where designs are built and tested?

A. Prototyping
B. Brainstorming
C. Manufacturing
D. Analyzing

Powered by LearnUpon

# NOT BALANCED NON-PARALLEL CHOICES

Powered by LearnUpon

# NON-PARALLEL CHOICES

Which step in baking cookies involves a chemical change?

A. Mixing the flour and eggs
B. When baking soda is added
C. The final product is not hot anymore
D. When the dough or batter changes appearance in the oven

Powered by LearnUpon

# NON-PARALLEL CHOICES

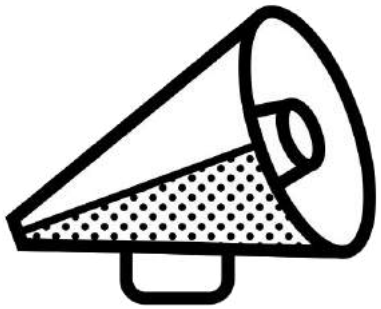

## REVISED

Which step of baking cookies involves a chemical change?

A. Mixing the flour and eggs

B. Adding the dry ingredients

C. Heating the dough in the oven

D. Cooling the cookies on a rack

Powered by LearnUpon

# 1900 – 1910
# 1910 – 1920:
# OVERLAPPING CHOICES

Powered by LearnUpon

# OVERLAPPING ANSWER CHOICES

At what age do boys generally reach the end of adolescence?

A. 12-15

B. 15-17

C. 17-20

D. 20-23

Powered by LearnUpon

# OVERLAPPING ANSWER CHOICES REVISED

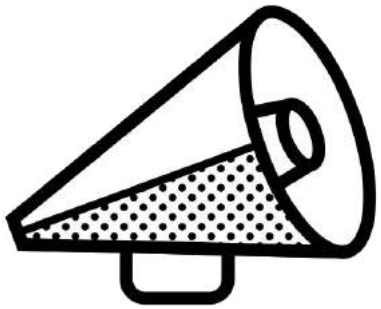

At what age do boys generally reach the end of adolescence?

A. 12-14

B. 15-17

C. 18-20

D. 21-23

Powered by LearnUpon

# ALL/NONE OF THE ABOVE:
# AKA THE MOMENT YOU'VE ALL BEEN WAITING FOR

Powered by LearnUpon

# ALL/NONE OF THE ABOVE

Which is a moon of Saturn?

A. Mimas

B. Dione

C. Titan

D. All of the above

Powered by LearnUpon

# ALL/NONE OF THE ABOVE

## REVISED

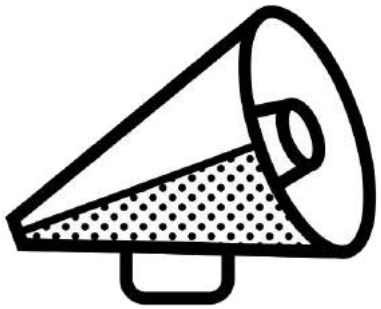

Which is a moon of Saturn?

A. Europa

B. Ganymede

C. Titan

D. Io

Powered by LearnUpon

# SCENARIOS AND ILLUSTRATIONS

Powered by LearnUpon

# UNNECESSARY SCENARIO

You are laying flooring for a square room measuring 10 feet on each side. You are using floor tiles that are 1 sq. feet. The tiles are sold for $15/sq yard.

How many square feet are in one yard?

A. 3 sq feet
B. 9 sq feet
C. 12 sq feet
D. 15 sq feet

Powered by LearnUpon

# UNNECESSARY SCENARIO REVISED

How many square feet are in one yard?

A. 3 sq feet

B. 9 sq feet

C. 12 sq feet

D. 15 sq feet

Powered by LearnUpon

# REALITY SHOW SCENARIO

Carolyn is a shift manager at a daycare facility. She is in charge of scheduling the team. Al is the parent of a child who attends the daycare. He cannot pick up his daughter, Alyssa on time and wants contact information of other parents to see if they can help him out and bring Alyssa to his cousin Rick's house.

## According to COPPA, what will Carolyn tell Al?

A. Carolyn will not provide any information
B. Carolyn will provide a list of employees
C. Carolyn will provide phone numbers of employees

Powered by LearnUpon

# REALITY SHOW SCENARIO REVISED

You are a shift manager at a daycare facility. You are in charge of scheduling the team. A parent of a child who attends the daycare calls and says he cannot pick up his daughter on time and wants contact information of other parents to arrange carpooling.

## According to COPPA, what information should you provide?

A. You will not provide any information
B. You will provide a list of employees
C. You will provide phone numbers of employees

Powered by LearnUpon

# ONE OFF SCENARIO

You have a camel farm and you are building a new building. One of the circuits has a 2 Ohm resistor.

## If the power sources is 6V, what is the the current?

A. 4.5 A

B. 7.0 A

C. 11.0 A

D. 18 A

Powered by LearnUpon

# ONE OFF SCENARIO REVISED

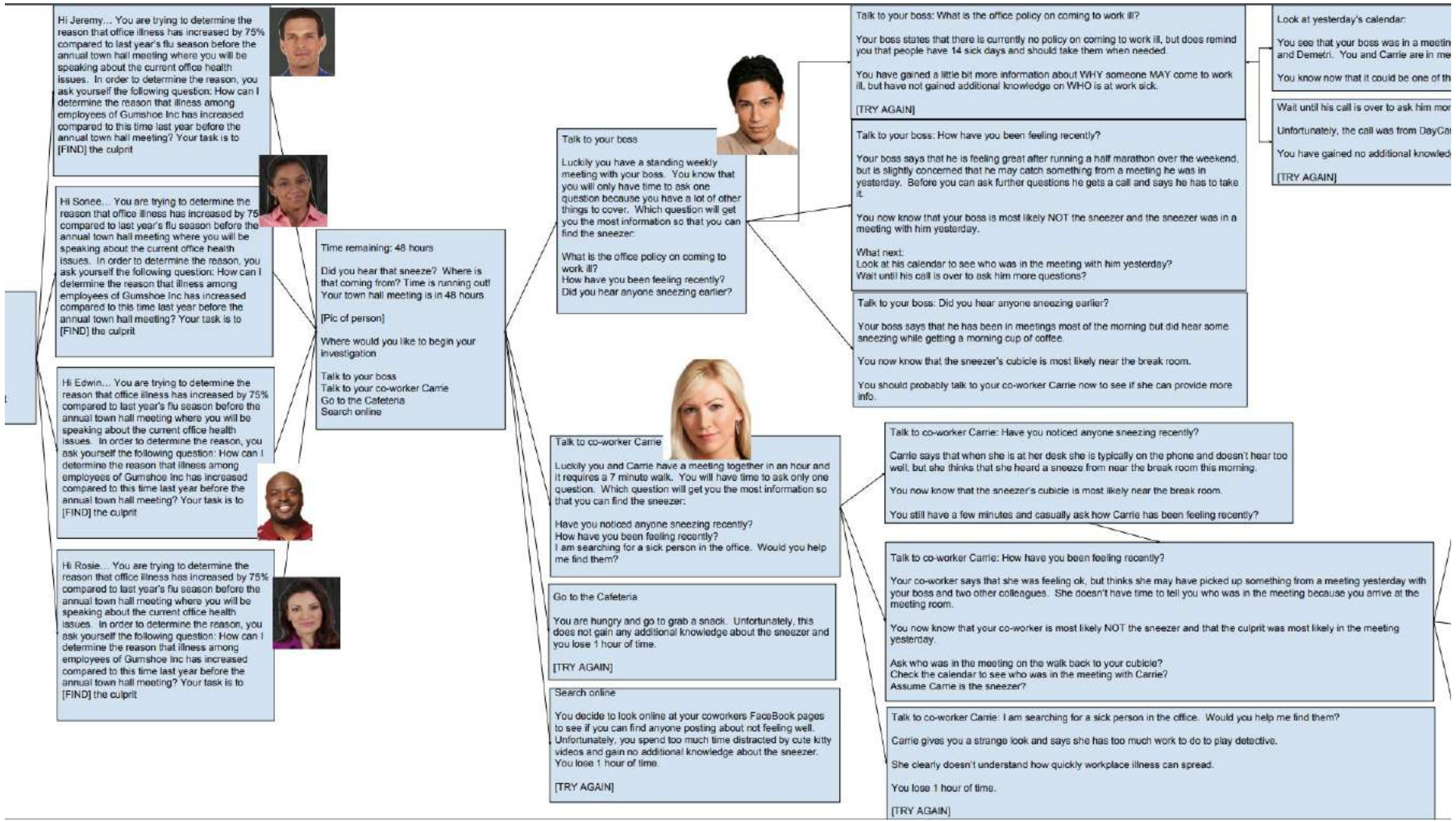

You have a camel farm and you are building a new building. One of the circuits has a 2 Ohm resistor. Your new building has a 6V power source.

1. What is the total current of the circuit?

2. How would the current change is the circuit was parallel?

3. Which resistor would need to be added for the total current to be 2.25A?

Powered by LearnUpon

Powered by LearnUpon

# Draw.io

# Twine

# Google Jamboard

# Klaxoon

# Explain Everything (iPad app)

-

**TOOLS TO HELP BUILD OUT SCENARIOS/BRANCHING**

Powered by LearnUpon

# BUILDING A PICK YOUR OWN PATH SCENARIO

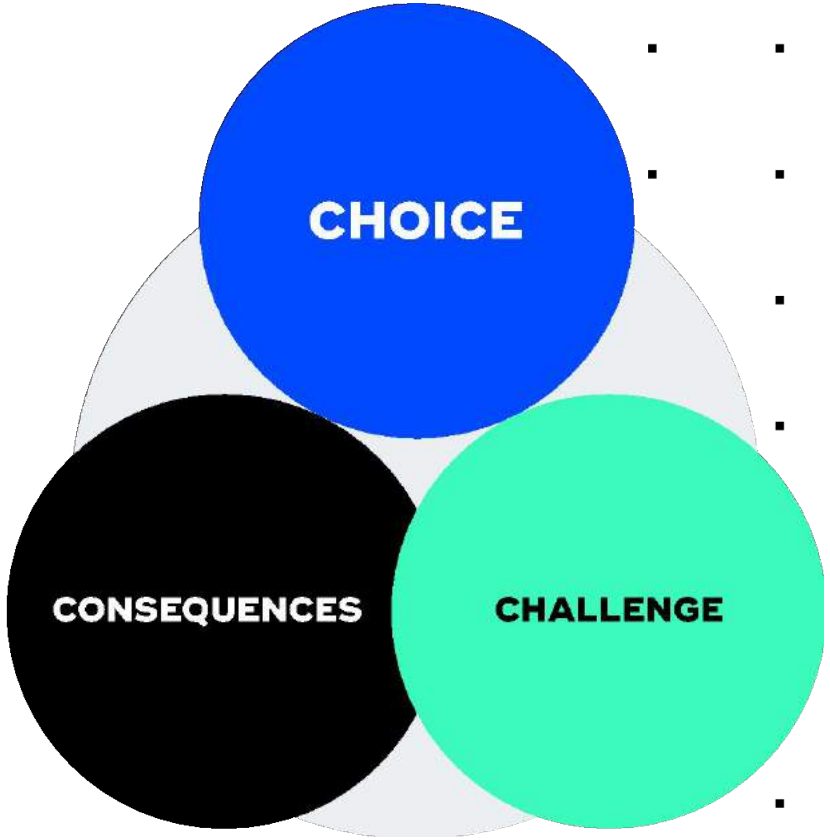


Powered by LearnUpon

3C Model: Tom Kuhlmann

**Choice:** What are the options for response/action?

**Challenge:** What am I being asked to do? What is in it for me? Why does this matter?

**Consequences:** What type of feedback will I receive for my choice?

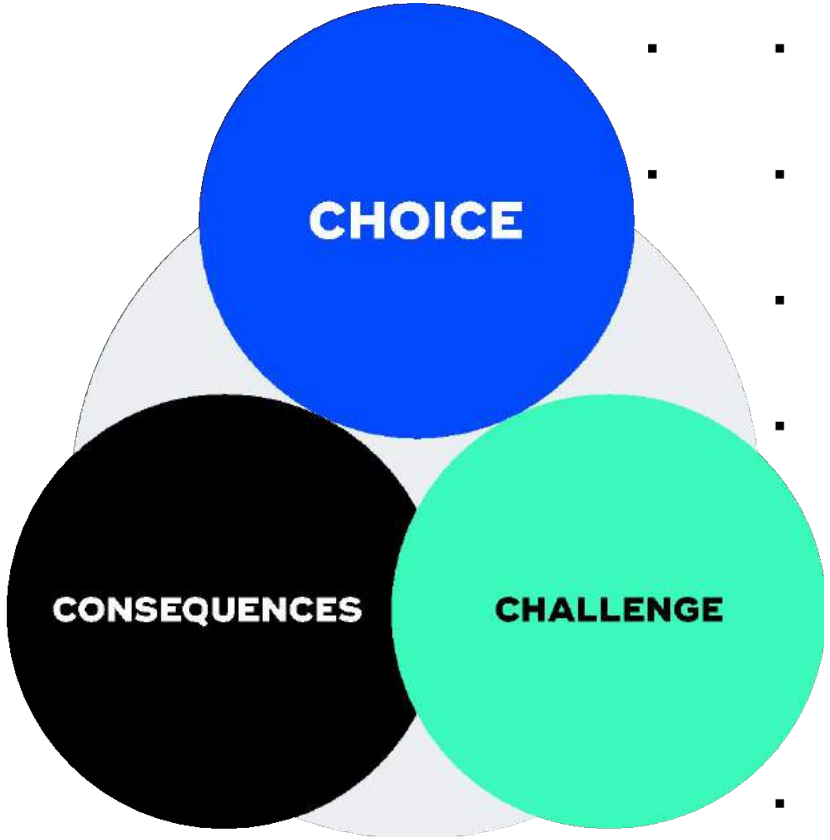


Powered by LearnUpon

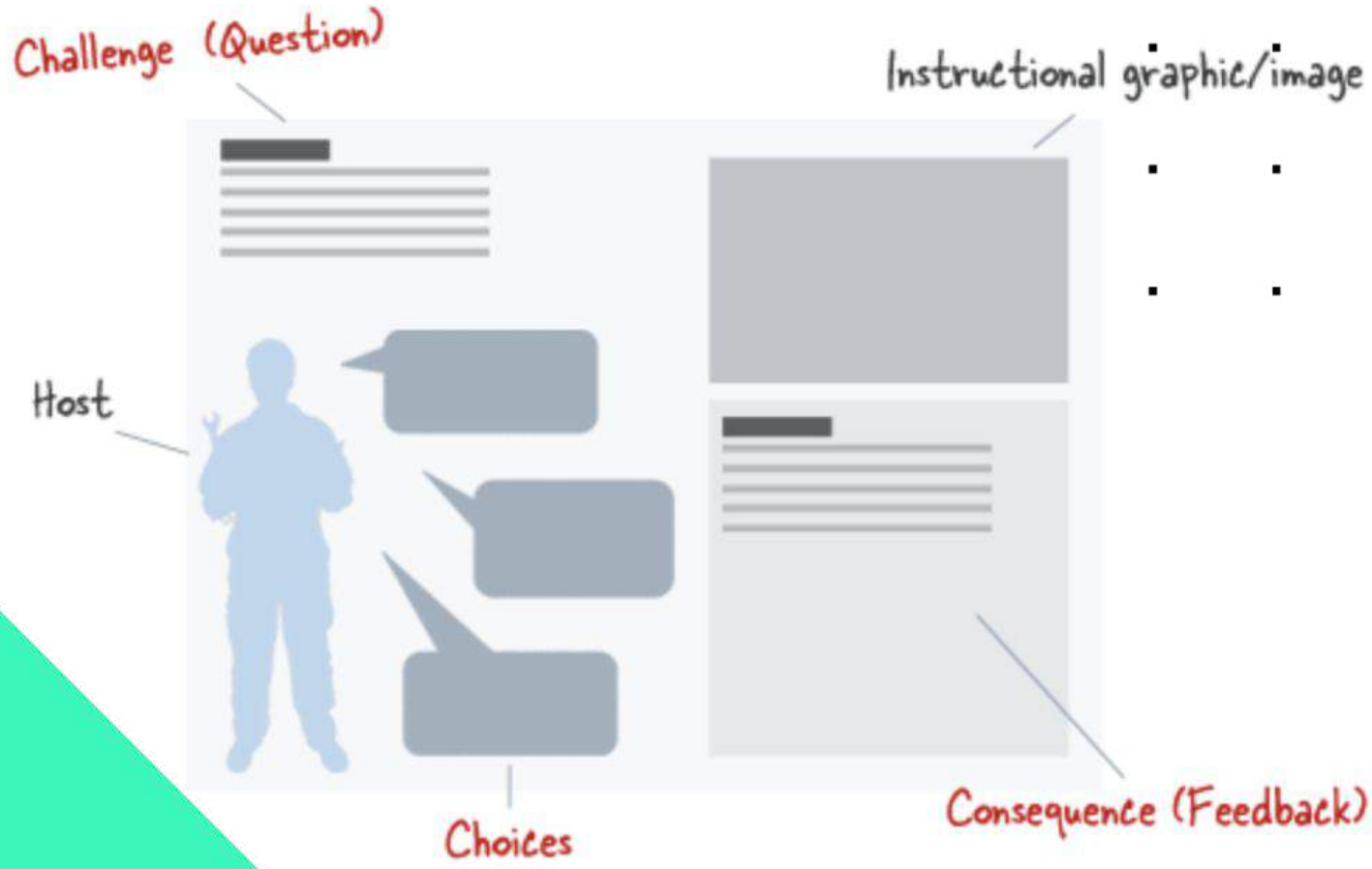


Image: Tom Kuhlmann

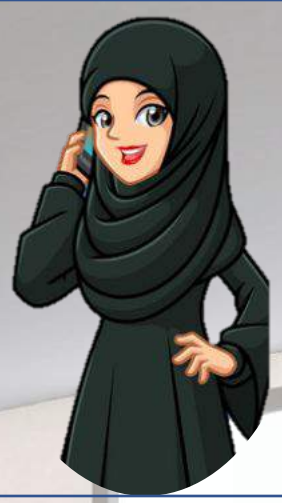

Challenge/Question
*Who are you in the scenario?
*Do you take on a character or are you in the environment?

Context
*What background do I need to know?
*Why is this a problem?
*What performance standard am I trying to address with this question?

Option 1 (Choice doesn't have permanent consequence)

Option 2 (Choice is risky and has its own branch)

Option 3 (Choice is preferred path and goes to the next anchor decision)

Feedback for selected choice here

Congrats! While your manager is out on paternity leave, you are the acting director. You have inherited some concerns around the office you need to address.  You receive multiple complaints about Azusa being disruptive in the office.

Azusa loves talking on her cellphone. Each day at work she calls and talks to her family and shares personal information and makes doctor's appointments from her desk.

Option 1

Option 2

Option 3

Feedback for selected choice here

# AVRIL LAVIGNE ILLUSTRATION

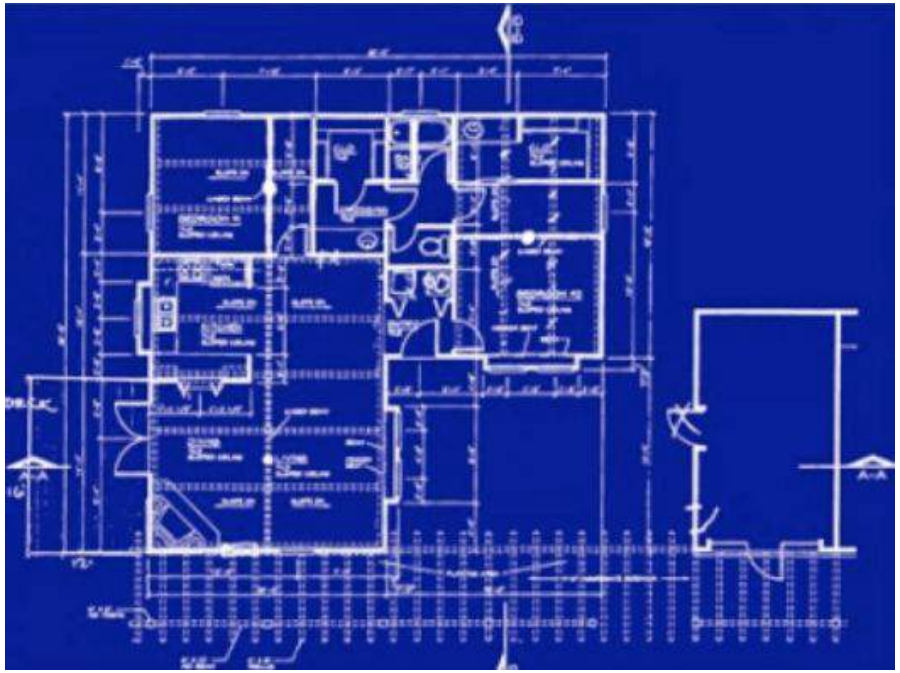

What is the area of the largest room in the diagram?

A. 122.7 feet

B. 153.7 feet

C. 212.8 feet

D. 456.4 feet

Powered by LearnUpon

# AVRIL LAVIGNE ILLUSTRATION
## REVISED

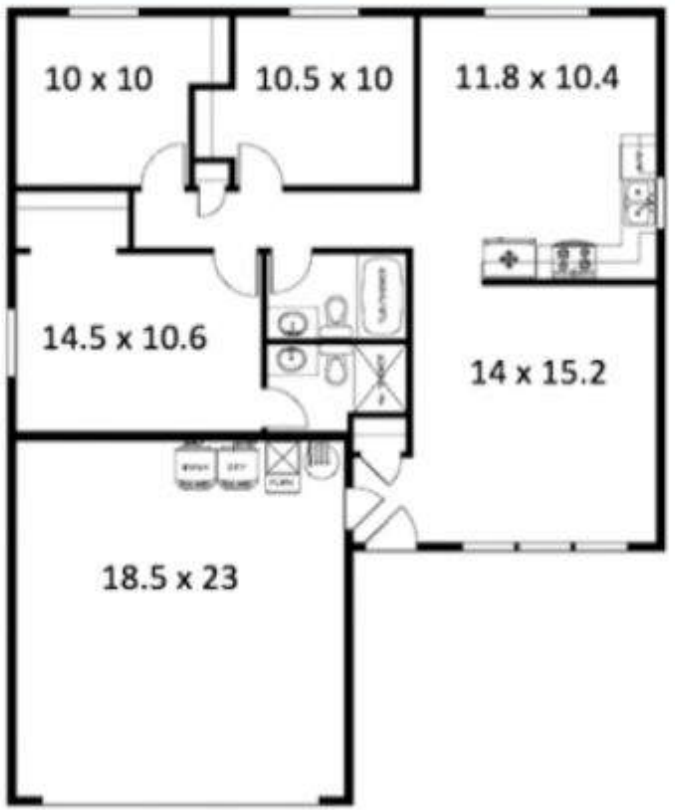

What is the area of the largest room in the diagram?

A. 122.7 feet

B. 153.7 feet

C. 212.8 feet

D. 456.4 feet

Powered by LearnUpon

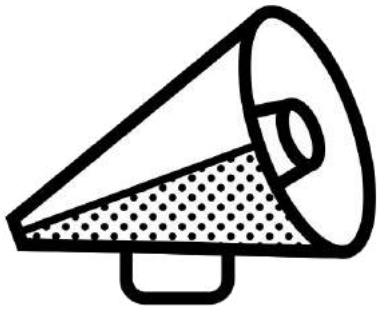

# COGNATE AND RIGOR

Powered by LearnUpon

# WEBB'S DEPTH OF KNOWLEDGE

A framework for dividing learner's cognitive tasks into increasing levels of difficulty and complexity.

| | | |
|---|---|---|
| DOK Level 1 | Recall | Who? What? Where? How? |
| DOK Level 2 | Application of Skills | How did it happen?<br>What is the result? |
| DOK Level 3 | Strategic Thinking | Why did it happen?<br>What was the cause and effect? |
| DOK Level 4 | Extended Thinking | What is the impact?<br>What might happen if... |

Powered by LearnUpon

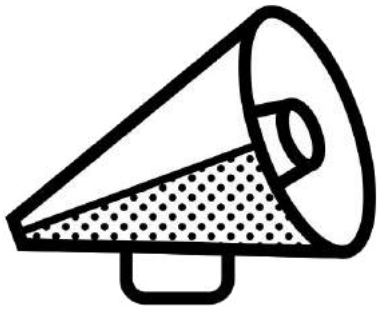

# EVALUATION

Powered by LearnUpon

# MY LEAST FAVORITE EVALUATION QUESTION OF ALL TIME

On a scale of 1-10, how likely are you to recommend this course to a friend?

Powered by LearnUpon

# MY FAVORITE EVALUATION BOOK

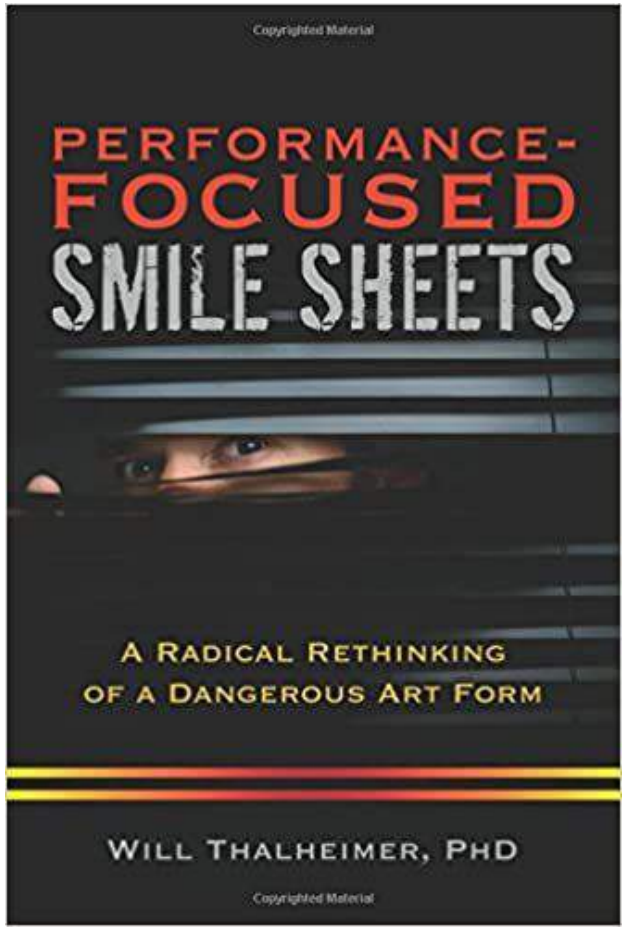

Sample questions that focus on motivation and performance, not the aesthetics of your learning experience.

Powered by LearnUpon

# Levels of Training

## AWARENESS TRAINING

Often lecture based

## PERFORMANCE TRAINING

Lecture + application + feedback + more practice

## PERFORMANCE TRAINING W/ PERFORMANCE ASSISTANCE

All of performance training but with post training application of the course material

Powered by LearnUpon

# 30/60/90 Plan

## 30 Days

Evaluate assessments and evaluation via styles and analytics

## 60 Days

Create measurable assessments that measure content knowledge, not deduction skills. Also create evaluations that give you data you can use.

## 90 Days

Become an assessment & evaluation champion by spreading the good word with peers

Powered by LearnUpon

CONNECT WITH

# Cara

@caranorth11

/in/caranorth11

https://caranorth.net

instructionalredesign.com

caranorth11@gmail.com

youtube.com/c/unfilteredid

Powered by LearnUpon

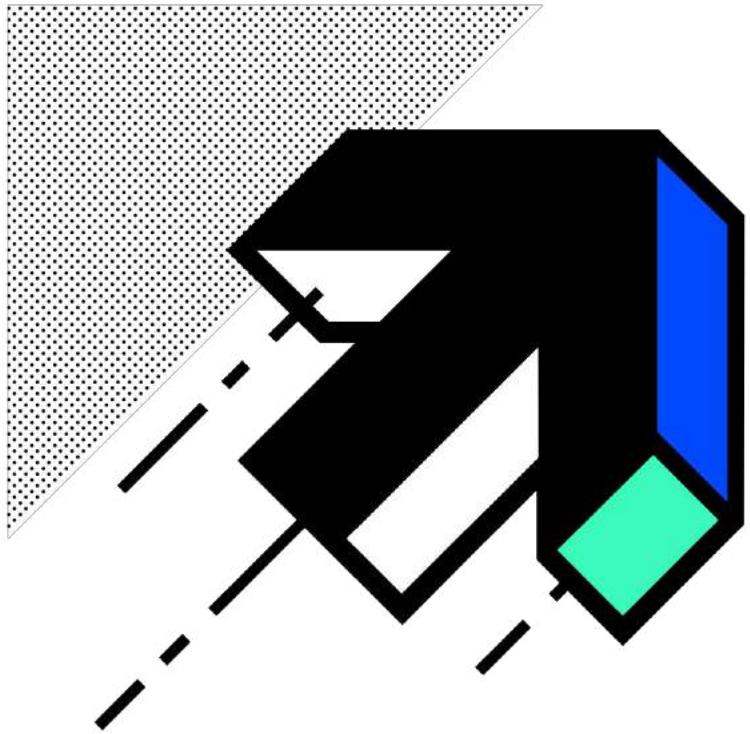

# THANK YOU!

Powered by LearnUpon